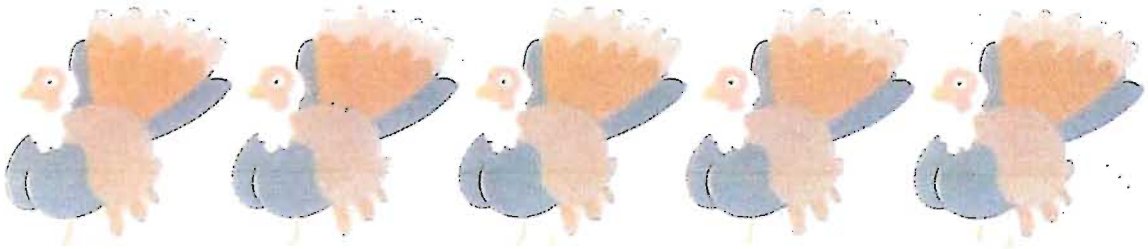

Where Have All The Turkeys Gone?

©TeachWithMe.com

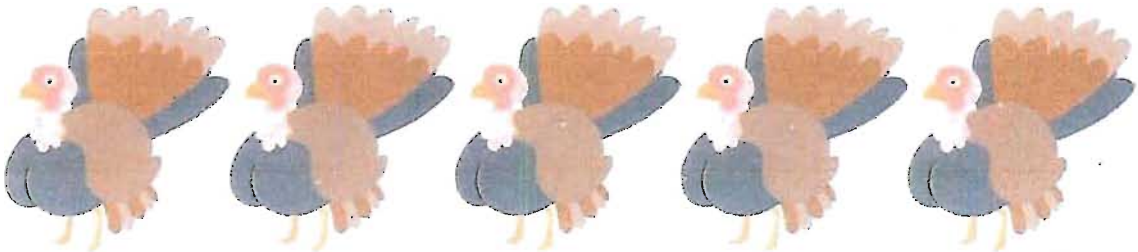

Where Have All The Turkeys Gone?

©TeachWithMe.com

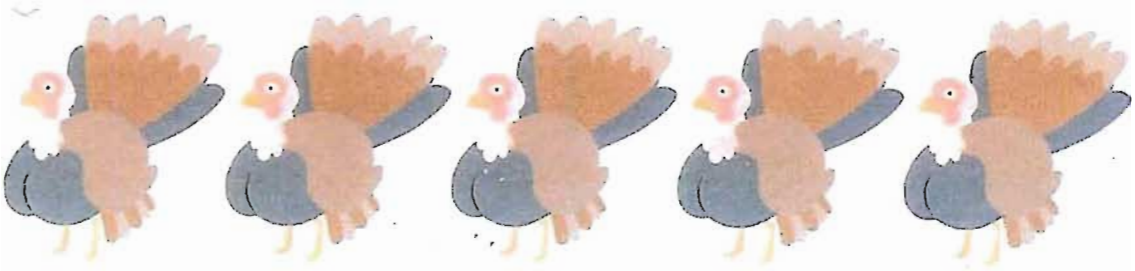

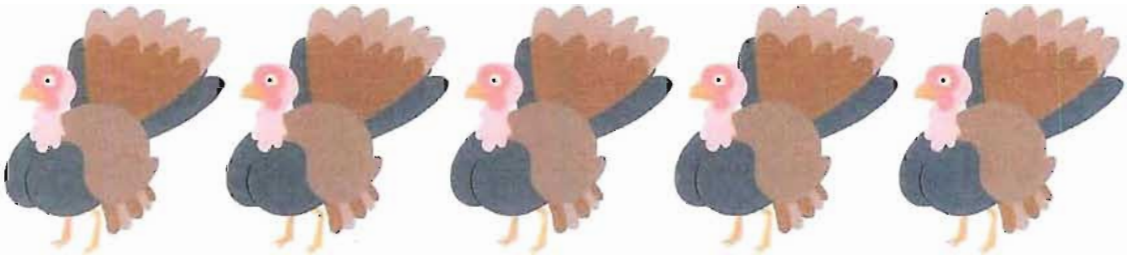

There were 5 turkeys. 1 disappeared.
That left 4.

5 − 1 = 4

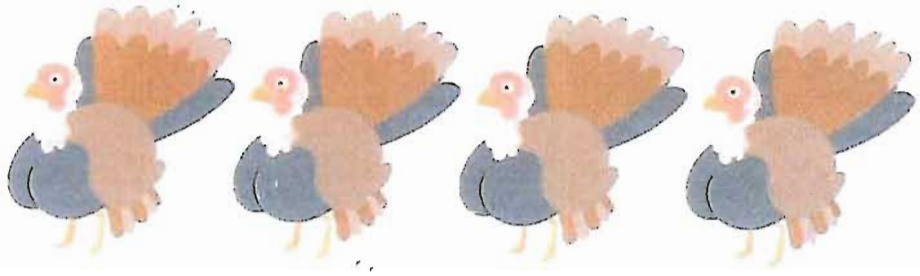

There were 5 turkeys. 1 disappeared.
That left 4.

5 − 1 = 4

There were 4 turkeys. I disappeared.
That left 3.

4 - 1 = 3

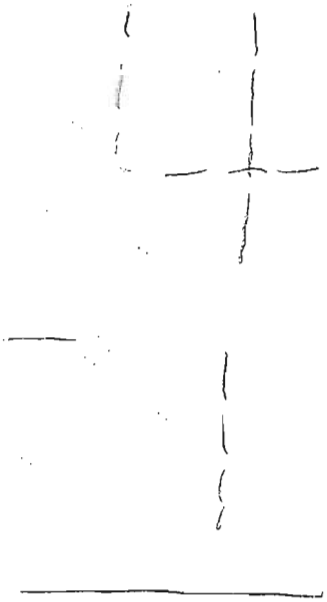

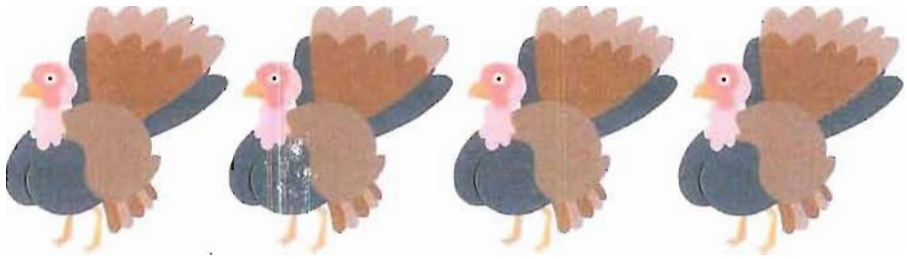

There were 4 turkeys. I disappeared.
That left 3.

4 - 1 = 3

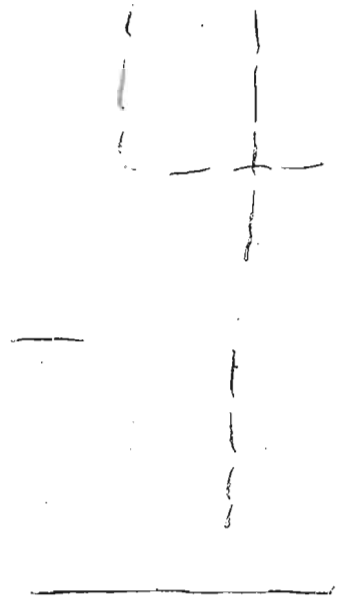

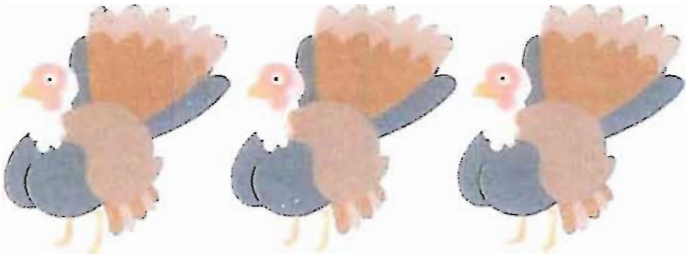

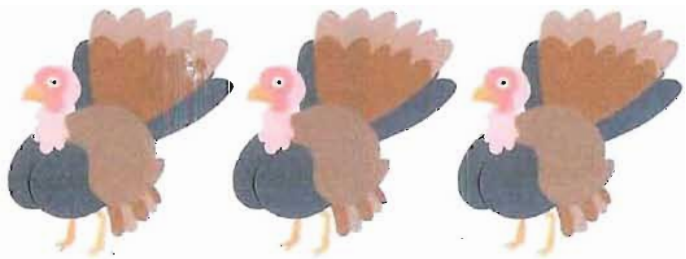

There were 3 turkeys. I disappeared.
That left 2.

$$3 - 1 = 2$$

$$\begin{array}{r} 3 \\ -\ 1 \\ \hline \end{array}$$

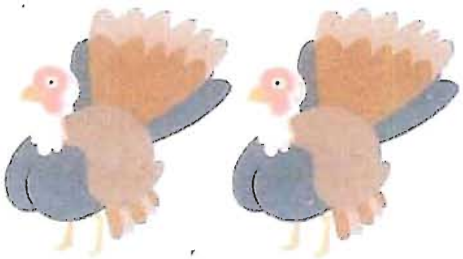

There were 3 turkeys. I disappeared.
That left 2.

$$3 - 1 = 2$$

$$\begin{array}{r} 3 \\ -\ 1 \\ \hline \end{array}$$

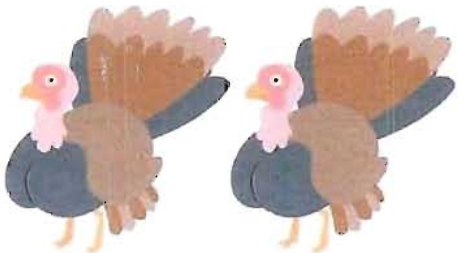

There were 2 turkeys. I disappeared.
That left 1.

2 − 1 = 1

2
− 1
___

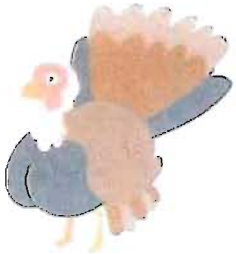

There were 2 turkeys. I disappeared.
That left 1.

2 − 1 = 1

2
− 1
___

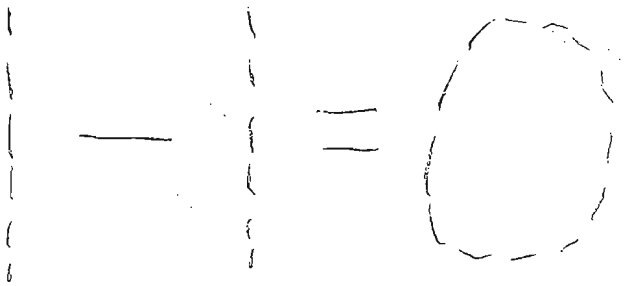

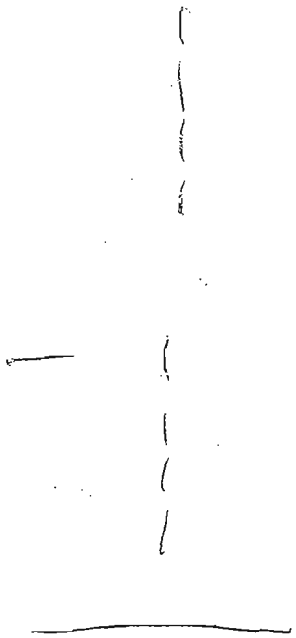

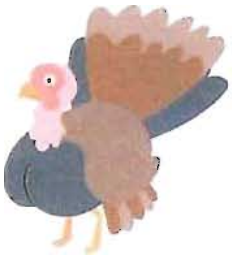

There was 1 turkey.
It disappeared. That left 0.
Where have all the turkeys gone?

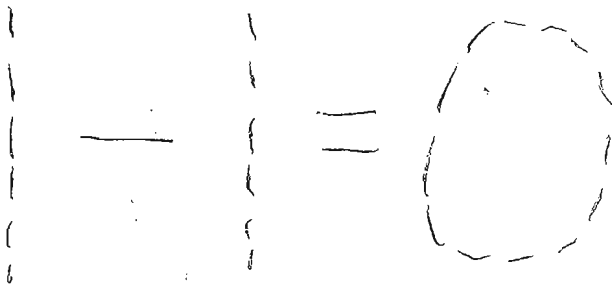

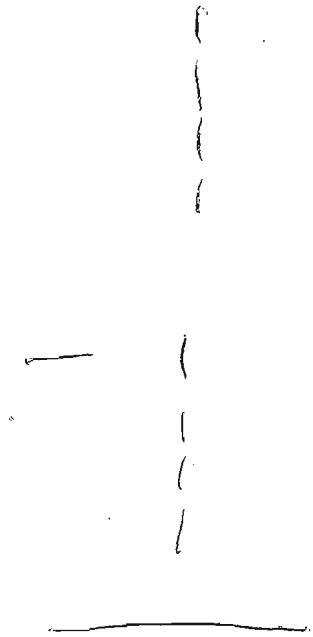

There was 1 turkey.
It disappeared. That left 0.
Where have all the turkeys gone?

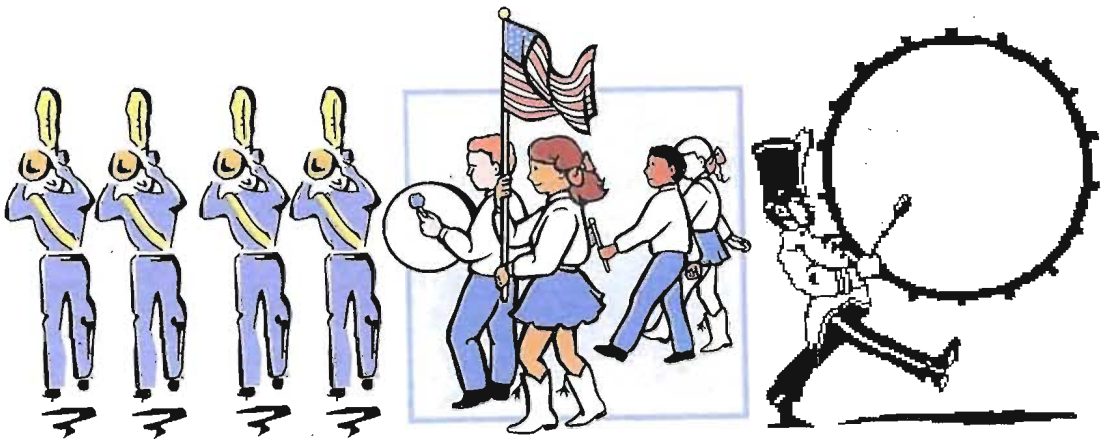

They ran away of course!
Thanksgiving's almost here!
Where did they run you ask?
To Macy's Thanksgiving Day Parade!

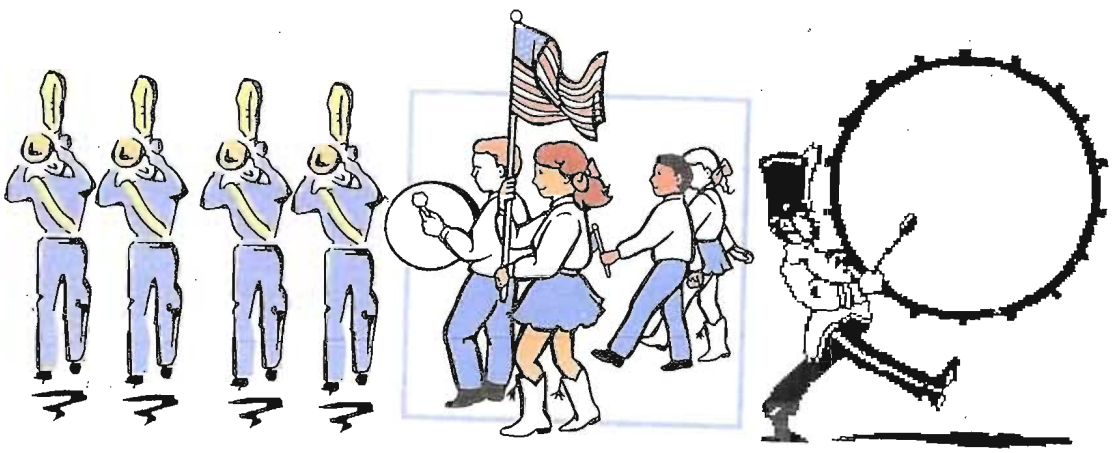

They ran away of course!
Thanksgiving's almost here!
Where did they run you ask?
To Macy's Thanksgiving Day Parade!